1. Reviser

Monday, October 26, 2020 8:52 AM

Dessinez les modèles Bohr pour

a)

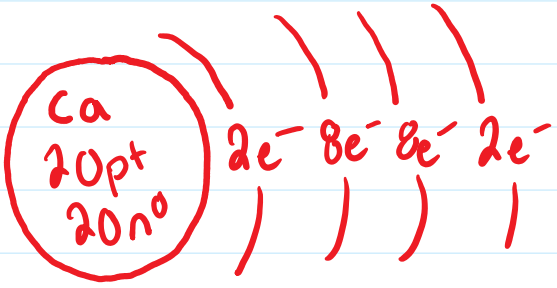

un atome de calcium

b)

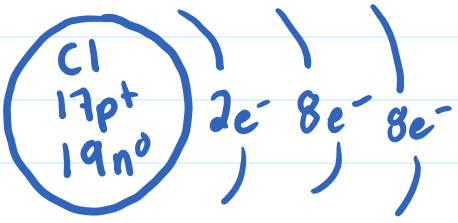

un ion de chlore

Cl^- → anion

b) nommez

a) $MgBr_2$

bromure de magnésium

b) K_2SO_3

sulfite de potassium

c) $Mo(OH)_2$

+2 1

hydroxyde de molybdène II

d) NH_4CN

cyanure d'ammonium

e) ScI_3

iodure de scandium

f) Fe_2S_3

2 3 2

sulfure de fer III

Écrivez les formules

a) nitrure de calcium

Ca_3N_2

b) carbonate de scandium

$Sc_2(CO_3)_3$

c) iodure de cobalt III

d) phosphate de titane IV

CoI_3

$Ti_3(PO_4)_4$

$Ti_4(PO_4)_3$

e) sulfate de yttrium

$Y_2(SO_4)_3$

f) phosphure de nickel II

Ni_3P_2